Month -03

New Syllabus _2022

Sector : Capital Goods And Manufacturing
Annual Pattern 1st Year NSQF Level- 4
INDUSTRIAL TRAINING INSTITUTE

3.1

TRADE : FITTER-Jr. **MONTHLY TEST : WEEK NO. 09 TO 12**

DATE : ☐☐☐☐☐☐☐☐ **SEAT NO :** ☐☐☐☐☐☐☐☐☐☐☐☐☐☐

TOTAL MARKS : 100 **TIME : 2 Hrs.** **PAPER-I** **TRADE CODE : 453**

Note : Attempt all the questions. All questions carry equal marks

1. Which part of the vernier caliper is used to set the vernier slide in any position on the beam?

A) Beam B) Thumb lever
C) Vernier scale D) Movable jaw

2. Which is the integral part of beam scale in vernier caliper?

A) Fixed jaw
B) Depth bar
C) Thumb lever
D) Movable jaw

3.

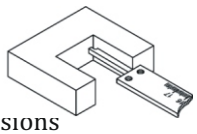

What is the application of vernier caliper shown in figure?

A) Measuring pitch
B) Measuring depth
C) Measuring external dimensions
D) Measuring internal dimensions

4. Which part is an integral part of the stock in a vernier bevel protractor?

A) Dial B) Main scale
C) Disc D) Vernier scale

5. What is the value of one main scale division in a vernier bevel protractor?

A) 1 degree B) 2 degree
C) 5 minutes D) 0.5 degree

6. What is the value of one vernier scale division in a vernier bevel protractor?

A) 116 minutes
B) 118 minutes
C) 115 minutes
D) 117 minutes

7. Where the dial is fixed in the dial caliper?

A) On the dial hand
B) On the fixed jaw
C) On the beam scale
D) On the movable jaw

8. What is the accuracy of a digital caliper?

A) 0.1 mm
B) 0.5 mm
C) 0.02 mm
D) 0.01 mm

9.

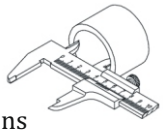

What is the application of vernier caliper shown in figure?

A) Measuring pitch
B) Measuring depth
C) Measuring external dimensions
D) Measuring internal dimensions

10. Which device is used for holding the straight shank drills?

A) Arbor B) Drill chuck
C) Spindle D) Work table

11. Which device is used to hold bigger size drills than machine spindle diameter?

A) Arbor B) Sleeve
C) Drill chuck D) Sockets

12. How zero setting is to be done in a digital caliper?

A) Press the zero button
B) Press the on/off button
C) Press the metric/inch button
D) Join fixed and movable jaw then press zero button

13. How many degrees are graduated on the circumference of disc of vernier bevel protractor?

A) 90° B) 180°
C) 360° D) 270°

14. Which part of the drilling machine is provided with T slots for fitting bolt heads?

A) Base B) Feed handle
C) Spindle D) Drilling machine table

15.

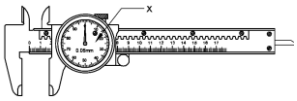

What is the name of the part marked 'x'?

A) Pinion B) Caliper dial
C) Dial hand D) Beam scale

16. What is the name of the speed at which cutting edge passes over the material while cutting?

A) Feed B) Normal speed
C) Spindle speed D) Cutting speed

17. Which material is used to make hand taps?

A) Mild steel
B) Stainless steel
C) Low carbon steel
D) High speed steel

18. Which tap is used to start the thread while tapping?

A) T Plug tap
B) Taper tap
C) Bottoming tap
D) Intermediate tap

19. Which tap is used to finish the threads of a blind hole to the correct depth?

A) Taper tap
B) Second tap
C) Bottoming tap
D) Intermediate tap

20.

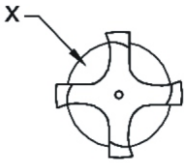

What is the name of the part marked 'x' in hand tap?

A) Flute
B) Taper thread
C) Cutting face
D) Square shank

21. Which tap wrench is more suitable for large diameter taps?

A) Box type tap wrench
B) Bar type tap wrench
C) T-handle tap wrench
D) Solid type tap wrench

22. Which is the most commonly used type of tap wrench?

A) Adjustable socket
B) Solid type tap wrench
C) T - handle tap wrench
D) Double ended adjustable tap wrench

23. How many number of punches are in a letter punch set?

A) 26 B) 28
C) 27 D) 29

24.

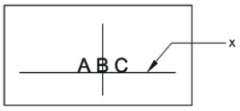

What is the name of the line marked 'x'?

A) Base line
B) Horizontal line
C) Centre line
D) Reference line

25. How many different sizes of Morse tapers provided in drills?

A) MT 1 to MT4
B) MT 1 to MT5
C) MT 1 to MT3
D) MT 1 to MT10

26.

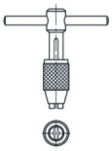

What is the name of tap wrench shown in Figure?

A) Solid type tap wrench
B) T-handle tap wrench
C) Bar type tap wrench
D) Double ended adjustable tap wrencn

27.

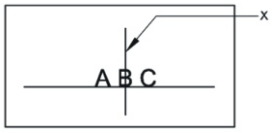

What is the name of the line marked 'x'?

A) Base line
B) Centre line
C) Vertical line
D) Reference line

28. What is the process of raising a strip of metal around the end of a round pipe?

A) Beading
B) Forming
C) Braising
D) Crimping

29. What is the process of turning an edge on a circular piece of metal?

A) Burring
B) Braising
C) Crimping
D) Embossing

30. Which fasteners are used to join two pieces of sheet metal together?

A) Keys
B) Bolts
C) Rivets
D) Cotters

31. What is the process of covering an area of metal with molten solder?

A) Tinning B) Burring
C) Crimping D) Embossing

32. Which tool is used for measuring and determining the thickness of a metal sheet?

A) Gauge
B) Vernier caliper
C) Stake
D) Outside micrometer

33.

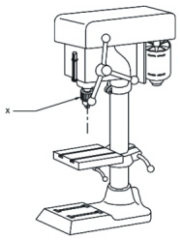

What is the name of the part marked 'x'?

A) Spindle
B) Drill chuck
C) Work table
D) Chuck key

34.

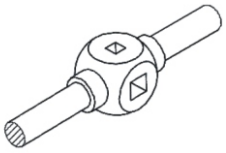

What is the name of the tap wrench shown?

A) Bar type tap wrench
B) T-Handle tap wrench
C) Solid type tap wrench
D) Box type tap wrench

35. How metal sheets are specified?

A) By their length
B) By their thickness
C) By their standard gauge numbers
D) By their type of material and thickness

36. What is the appearance of hot rolled sheets?

A) Reddish colour
B) Bluish black appearance
C) Bright silvery appearance
D) Plain silver whitish appearance

37. Which coated iron is known as galvanised iron?

A) Tin coated iron
B) Zinc coated iron
C) Copper coated iron
D) Aluminium coated iron

38. Which article is made by tinned plate?

A) Windows B) Kitchenware
C) Heating ducts D) Furnace fittings

39. Why aluminium sheets are used in construction of airplanes?

A) Light in weight
B) Appearance is good
C) It can be welded easily
D) It can be soldered easily

40.

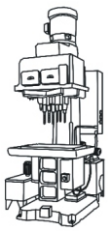

What is the name of the drilling machine shown in figure?

A) Gang drilling machine
B) Radial drilling machine
C) Pillar drilling machine
D) Multi spindle head drilling machine

41. Which tap wrench is more useful to work in restricted places and is turned with one hand only?

A) Bar type tap wrench
B) T-Handle tap wrench
C) Solid type tap wrench
D) Box type tap wrench

42. Which shearing machine is operated by foot?

A) Press brake
B) Guillotine shear
C) Squaring shear
D) Hand lever shear

43. What is the appearance of cold rolled sheets?

A) Reddish colour
B) Bluish black appearance
C) Bright silvery appearance
D) Plain silver whitish appearance

44. Which is provided to hold the sheet firmly in squaring shear?

A) Back gauge B) Front gauge
C) Sheet holder D) Square gauge

45.

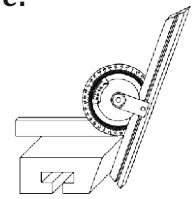

What is the application of a vernier bevel protractor shown in figure?

A) Checking flatness
B) Setting work holding device
C) Measuring obtuse angles (more than 90°)
D) Measuring acute angles (less than 90°)

46. Which punches are used for better impression by applying more than one stroke?

A) High quality punches
B) Small size punches
C) Middle size punches
D) Large size letter and number punches

47. Which sheet is the cheapest metal sheet?

A) Copper sheets
B) Black iron sheets
C) Stainless steel sheets
D) Galvanised iron sheets

48. Which part is adjustable and is kept at right angles to the cutting blade in squaring shear?

A) Back gauge B) Cross head
C) Front gauge D) Square gauge

49. Which metal sheet is used for making the highly corrosive acid tanks?

A) Lead sheet B) Copper sheet
C) Black iron sheet D) Galvanised iron

50.

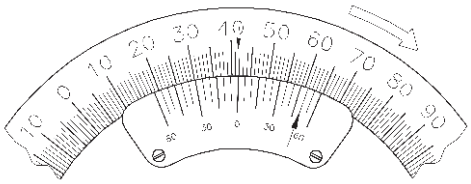

What is the reading of the vernier bevel protractor shown?.

A) 41° 40' B) 41° 55'
C) 41° 50' D) 42° 05

SCAN ME

www.visionprakashan.com

Month -03

New Syllabus _2022

Sector : Capital Goods And Manufacturing

Annual Pattern 1st Year NSQF Level- 4

INDUSTRIAL TRAINING INSTITUTE

3.1

TRADE : FITTER-Jr. **MONTHLY TEST : WEEK NO. 09 TO 12**

DATE : | | | | | | | | |

PAPER-I

TRADE CODE : 4 5 3

TOTAL MARKS : 100

ANSWER KEY

Note : Attempt all the questions. All questions carry equal marks

Q.No.	ANS
1	B
2	A
3	B
4	A
5	A
6	C
7	D
8	D
9	D
10	B
11	D
12	D
13	C
14	D
15	B
16	D
17	D
18	B
19	C
20	A
21	B
22	D
23	C
24	A
25	B

Q.No.	ANS
26	B
27	B
28	A
29	A
30	C
31	A
32	A
33	B
34	C
35	C
36	B
37	B
38	D
39	A
40	D
41	B
42	C
43	D
44	C
45	D
46	D
47	B
48	D
49	A
50	C